What's wrong with the code?

Creating a Shape Calculator

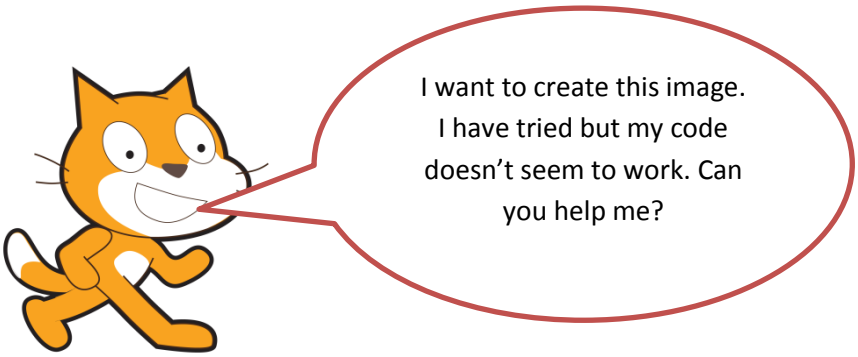

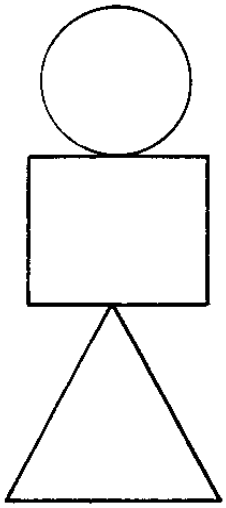

The first program I wrote is below. Can you work out what is wrong with it?

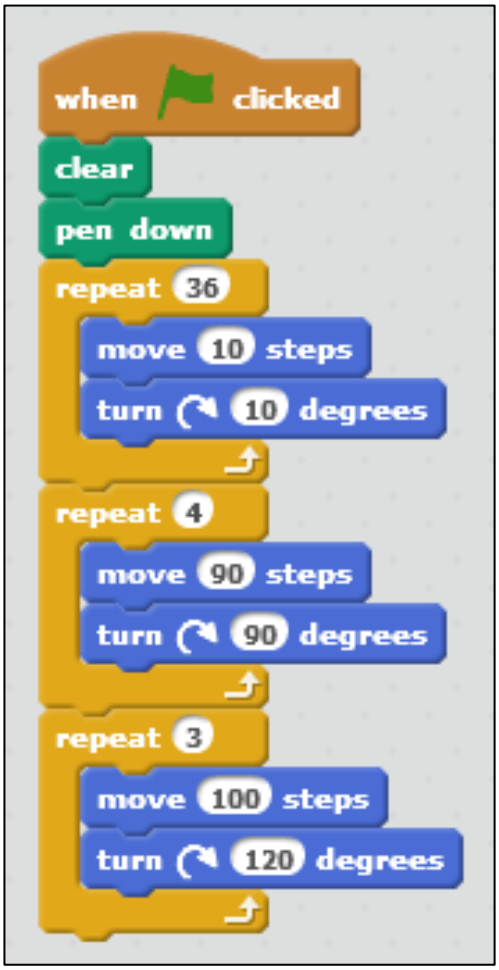

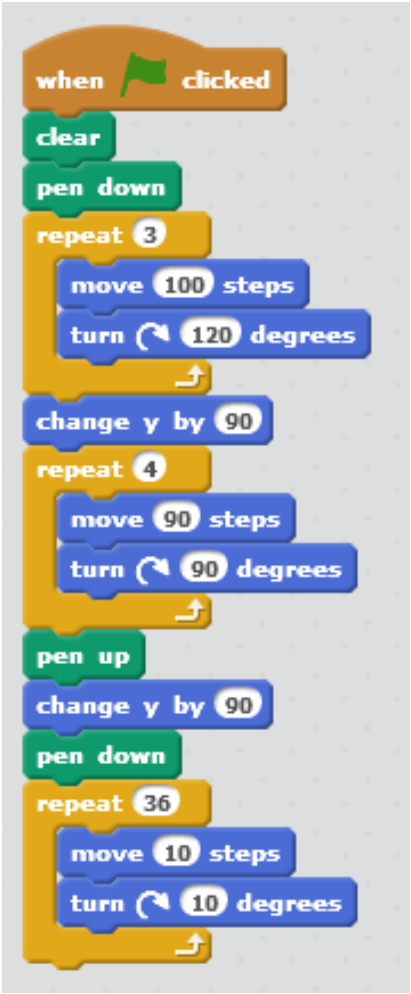

I did try and fix my program and it produced a much better result. But it still didn't work properly. Can you work out what I did differently? What would the end result have been?

What other changes would need to be made in order to get the image I need? Can you program the correct solution? Use the space below for your notes.